Expressing Fractions Numerically

Name:

Write the shaded amount as a fraction.

1) 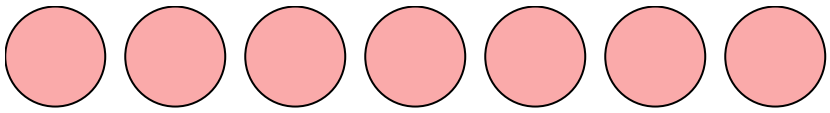

2) 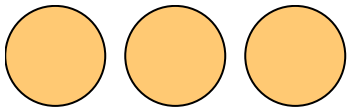

3) 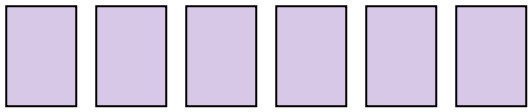

4) 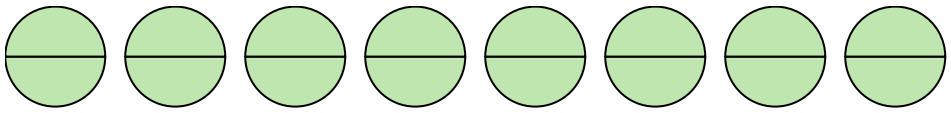

5) 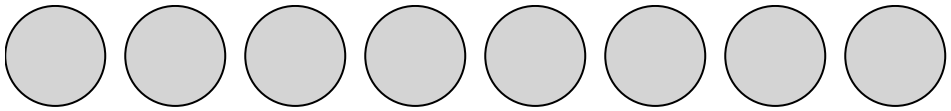

6) 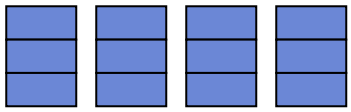

7) 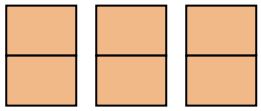

8) 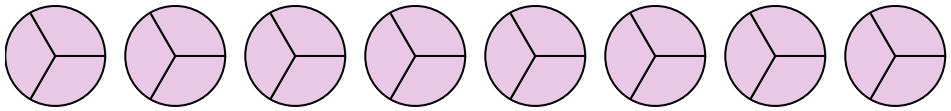

9) 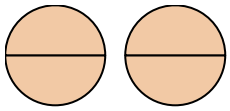

10) 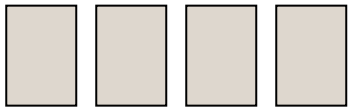

11) 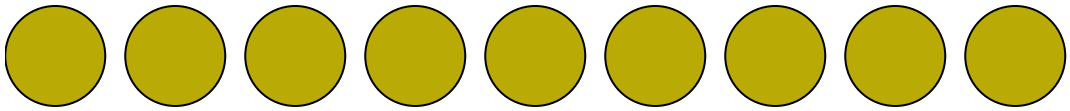

12) 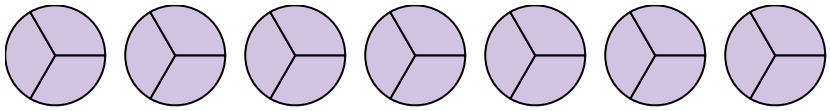

13) 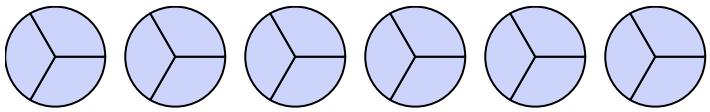

14) 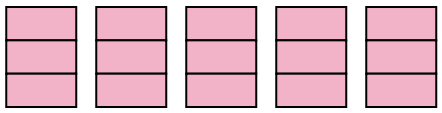

Answers

1. _____
2. _____
3. _____
4. _____
5. _____
6. _____
7. _____
8. _____
9. _____
10. _____
11. _____
12. _____
13. _____
14. _____

1-10	93	86	79	71	64	57	50	43	36	29
11-14	21	14	7	0						

Expressing Fractions Numerically

Name: **Answer Key**

Write the shaded amount as a fraction.

1) 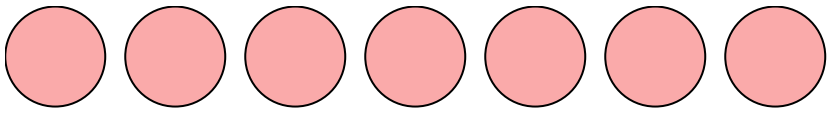

2) 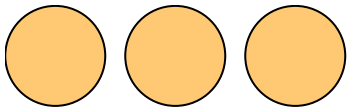

3) 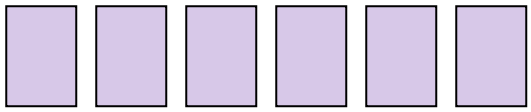

4) 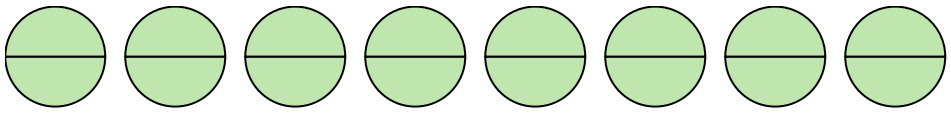

5) 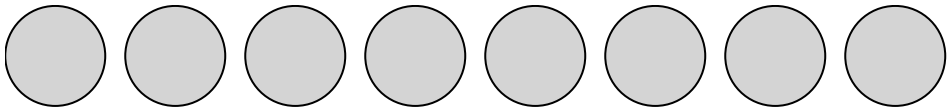

6) 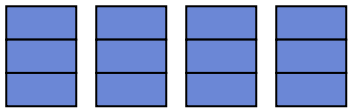

7) 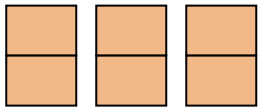

8) 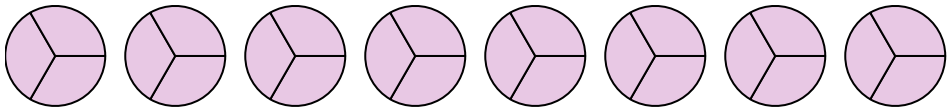

9) 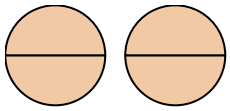

10) 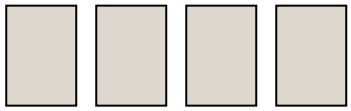

11) 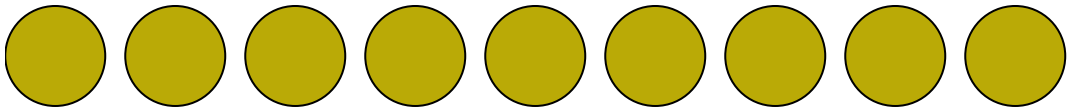

12) 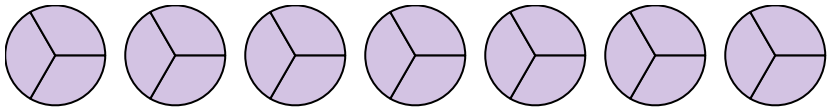

13) 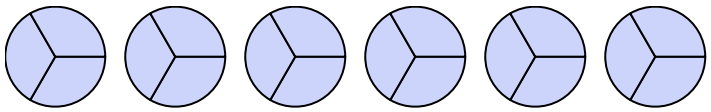

14) 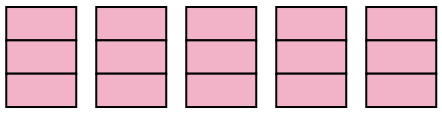

Answers

1. $\frac{7}{1}$
2. $\frac{3}{1}$
3. $\frac{6}{1}$
4. $\frac{16}{2}$
5. $\frac{8}{1}$
6. $\frac{12}{3}$
7. $\frac{6}{2}$
8. $\frac{24}{3}$
9. $\frac{4}{2}$
10. $\frac{4}{1}$
11. $\frac{9}{1}$
12. $\frac{21}{3}$
13. $\frac{18}{3}$
14. $\frac{15}{3}$

1-10	93	86	79	71	64	57	50	43	36	29
11-14	21	14	7	0						